edexcel

GCSE Mathematics Practice Tests: Set 3

Paper 2F (Calculator)

Time: 1 hour 30 minutes

You should have: Ruler graduated in centimetres and millimetres, protractor, pair of compasses, pen, HB pencil, eraser, calculator.

Instructions

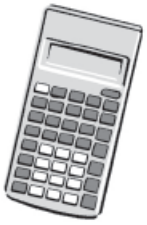

- Use **black** ink or ball-point pen.
- **Fill in the boxes** at the top of this page with your name, centre number and candidate number.
- Answer **all** questions.
- Answer the questions in the spaces provided – *there may be more space than you need.*
- **Calculators may be used.**
- Diagrams are NOT accurately drawn, unless otherwise indicated.
- You must **show all your working out.**

Information

- The total mark for this paper is 80
- The marks for **each** question are shown in brackets – *use this as a guide as to how much time to spend on each question.*

Advice

- Read each question carefully before you start to answer it.
- Keep an eye on the time.
- Try to answer every question.
- Check your answers if you have time at the end.

ALWAYS LEARNING PEARSON

This publication may only be reproduced in accordance with Pearson Education Limited copyright policy.
©2016 Pearson Education Limited.

Answer ALL questions.

Write your answers in the spaces provided.

You must write down all the stages in your working.

1. 5 pencils cost £1.85

Work out the cost of 9 of these pencils

÷5 5 : £1.85 ÷5

1 : 0.37

×9 9 : £3.33 ×9

£.....

(Total 2 mark)

2.

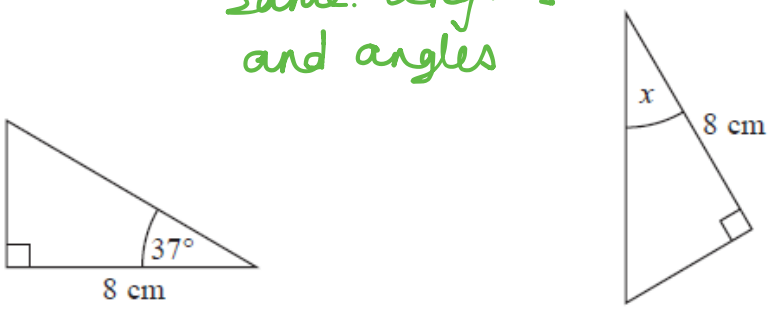

Diagram **NOT** accurately drawn

These two triangles are congruent

Same. lengths and angles

(*a*) Write down the size of the angle marked *x*.

37 .....°

(1)

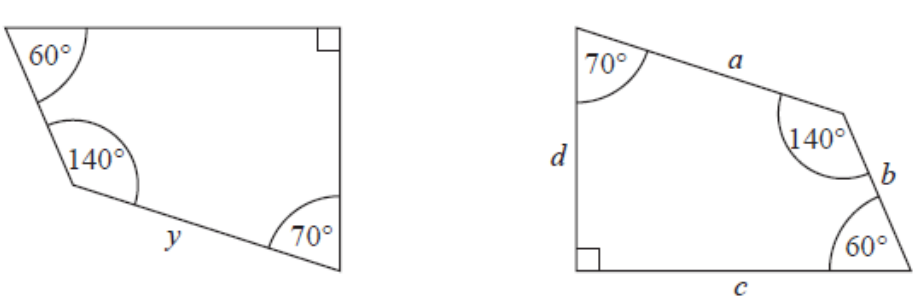

Diagram **NOT** accurately drawn

These two quadrilaterals are congruent.

Side *y* is equal to one of the sides, *a* or *b* or *c* or *d*.

(*b*) Which side?

a .....

(1)

(Total 2 mark)

3.

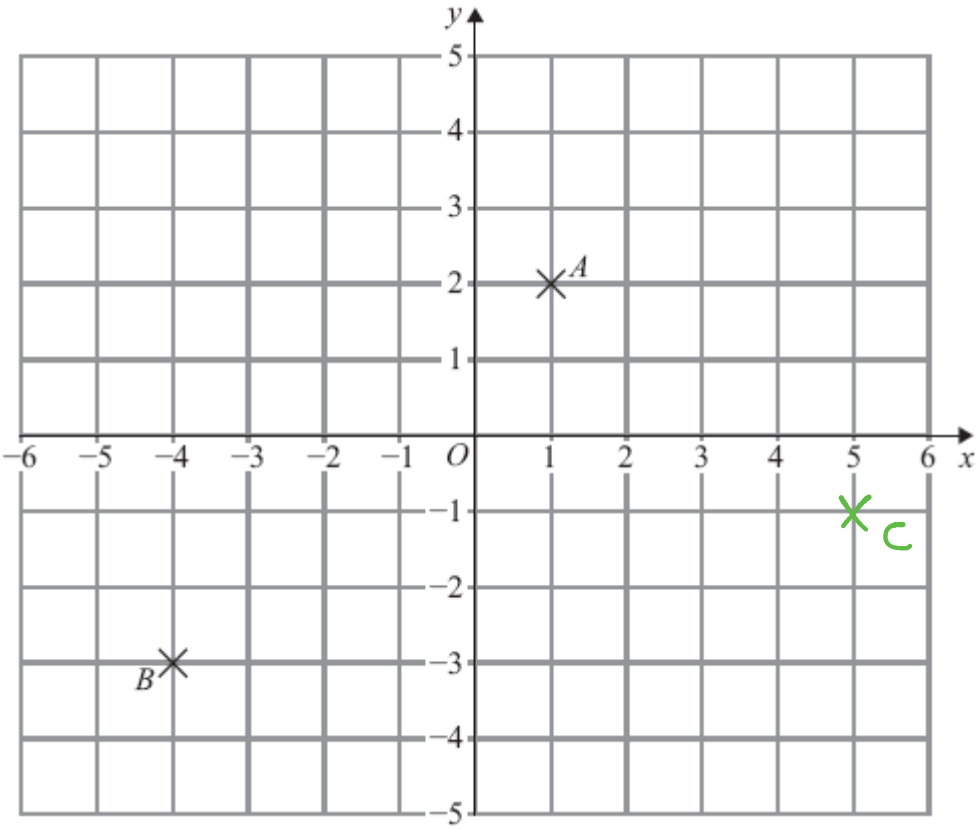

(*a*) (i) Write down the coordinates of the point *A*.

(1 , 2)

(ii) Write down the coordinates of the point *B*.

(−4 , −3)

(2)

(*b*) On the grid, plot the point (5, −1).
Label this point *C*.

(1)

(Total 3 mark)

4.

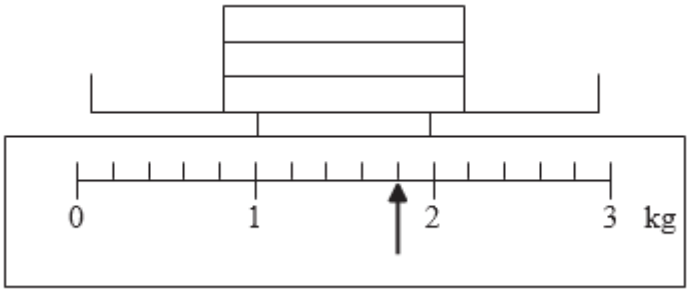

The scale shows the total weight of 3 boxes.

Each box is the same weight.

Work out the weight of one box.

3 boxes = 1.8kg ÷3

÷3 1 box = 0.6kg

..... kg

(Total 3 mark)

---

5. The table shows midday temperatures in four cities on one day in winter.

City	Midday temperature (°C)
Paris	2
Cardiff	–5
London	–3
Edinburgh	–1

(*a*) Which city had the lowest midday temperature?

Cardiff

(1)

By midnight, the temperature in London had fallen by 5°C.

(*b*) Work out the midnight temperature in London.

−3−5= −8°c

..... °C

(2)

(Total 3 marks)

---

6. Here is a café menu.

Menu	
Cup of tea	75p
Cup of coffee	95p
Can of cola	80p
Beefburger	£1.65
Hot dog	£1.40

Kerry buys **one** beefburger and **one** can of cola.

(*a*) Work out the total cost.

1.65
0.80
£2.45

£.....

(2)

Tyler wants to buy 2 hot dogs, a cup of tea and a can of cola. He has a £5 note.

(*b*) Does Tyler have enough money?
Give reasons for your answer.

2 × 1.40 = 2.80
0.75
+0.80
£4.35

He does have enough

(3)

(Total 5 marks)

7. (*a*) Work out the number which is exactly halfway between 1.2 and 1.4

$\frac{1.2 + 1.4}{2} = 1.3$

..... **(1)**

(*b*) Change 0.4 kilograms to grams.

$0.4 \times 1000 = 400g$

..... grams **(1)**

(*c*) Change 90 km/h into metres/second.

90 km = 1 hr

90 000 m = 1 hr

90 000 m = 3600 sec

÷3600 250 m = 1 sec ÷3600

..... metres/second **(2)**

(Total 4 marks)

250 metres/second

8. Here is a list of numbers.

4 3 5 9 10 5 6 3 4

(*a*) Work out the median.

3, 4, 4, 5, 5, 6, 8, 9, 10

5

.....

(2)

(*b*) Work out the mean.

$\frac{54}{9}$

6

.....

(2)

(Total 4 mark)

$\frac{360}{120} = 3$

9.

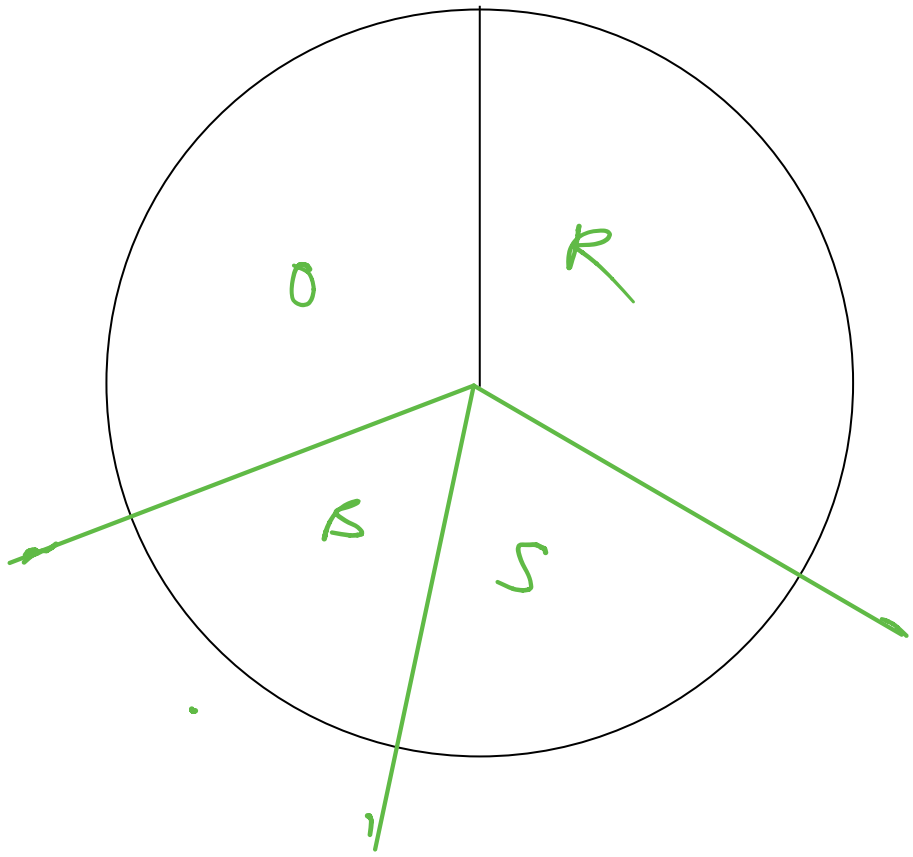

There are 120 cars in a car park.

Colour of car	**Frequency**
Red	40 $\times 3 = 120°$
Silver	24 $\times 3 = 72°$
Blue	19 $\times 3 = 57°$
Other	37 $\times 3 = 111°$
	120 $\quad$ 360°

Draw an accurate pie chart for this information.

(Total 3 marks)

10. The cost of 1.5 kg of peaches is £0.84

The total cost of 3 kg of peaches and 2 kg of apples is £2.34

Work out the cost of 1 kg of apples.

1.5kg = 0.84

×2 3kg = £1.68 ×2

3kg + 2kg = 2.34

2.34
− 1.68
0.66

2kg = 0.66

1kg = 0.33

.....

(Total 3 marks)

11. Here is a rule for working out the volume of a pyramid.

> Multiply the base area by the height and then divide by 3

A pyramid has a base area of 9 cm^2 and a height of 4 cm.

(*a*) Use the rule to work out the volume of this pyramid.

$$V = \frac{9 \times 4}{3} = 12\ cm^3$$

..... cm^3

(2)

A different pyramid has a volume of 20 cm^3.
The base area of this pyramid is 10 cm^2.

(*b*) Work out the height of this pyramid.

$$h \rightarrow \times B \rightarrow \div 3 \rightarrow \frac{Bh}{3}$$

$$6cm \leftarrow \div 10 \leftarrow \times 3 \leftarrow 20$$

..... cm

(3)

(Total 5 marks)

12. Brian wants to go on holiday.
He is going to take out a loan of £500 to help pay for the holiday.

Brian will have to pay back the £500 plus 20% interest over 12 months. He will pay back the same amount of money each month.

How much money will he pay back each month?

$100 + 20 = 120\%$

$= 1.20$

$500 \times 1.2 = 600$

$600 \div 12 = £50$

£.....

(Total 4 marks)

---

13. (*a*) Work out $\frac{5}{9}$ of 72 kg.

$= 40kg$

.....kg

(2)

(*b*) Show that $\frac{1}{3} + \frac{4}{15} = \frac{3}{5}$

$5\times$ $5\times$

$\frac{5}{15} + \frac{4}{15} = \frac{9}{15}$

$= \frac{3}{5}$

(2)

(Total 4 marks)

14.

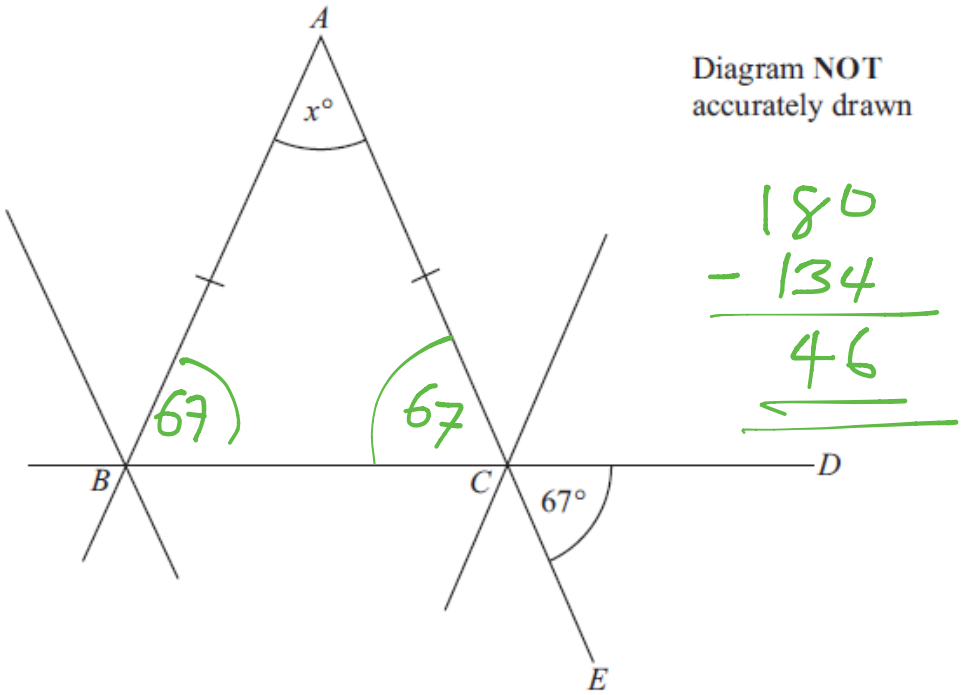

The diagram shows part of the design of a stained glass window.

180
− 134
46

ABC is an isosceles triangle. *BCD* and *ACE* are straight lines. Angle *DCE* = 67°.

Work out the size of the angle marked *x*°. Give reasons for your answer.

- Vertically opposite angles are equal
- Base angles in an isosceles triangle are equal.
- Angles in a triangle are equal.

(Total 4 marks)

15.

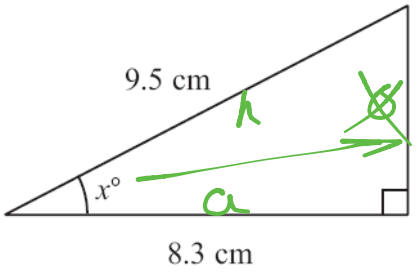

Diagram **NOT** accurately drawn

Work out the value of x.
Give your answer correct to 1 decimal place.

$\cos\theta = \frac{a}{h}$

$\cos x = \frac{8.3}{9.5}$

$x = \cos^{-1}\left(\frac{8.3}{9.5}\right)$

$= 29.1°$

$x =$ .....

(Total 3 marks)

16. Nails of length 35 millimetres are sold in three sizes of packets.

There are 20 nails in a small packet, costing £1.36
There are 50 nails in a medium packet, costing £3.30
There are 90 nails in a large packet, costing £6.03

Small	Medium	Large
£1.36	£3.30	£6.03
20 nails	50 nails	90 nails

(*a*) Which size of packet is the best value for money?
You must show clearly how you got your answer.

$\frac{20}{1.36}$ $\frac{50}{3.30}$ $\frac{90}{6.03}$

$= 14.7059$ $= 15.1515$ $= 15.9254$

Best value

(4)

Nails of different lengths are sold in mixed packets.

Here are the lengths, in millimetres, of the nails in a mixed packet.

20	35	49	30	45
40	50	25	39	30
30	37	47	55	28

(*b*) Draw an ordered stem and leaf diagram for this information.

2	0 5 8
3	5 0 9 0 0 7
4	9 5 0 7
5	0 5

2	0 5 8
3	0 0 0 5 7 9
4	0 5 7 9
5	0 5

Key : 5|3 is 53

(3)

(*c*) Find the median length.

$\frac{15+1}{2} = 8^{th}$ number

37 ..... mm

(1)

(Total 8 marks)

17. (a) Expand and simplify $(x + 9)(x - 3)$

$x^2 - 3x + 9x - 27$

$x^2 + 6x - 27$

.....

(2)

(*b*) Make *a* the subject of the formula $v = u + at$

$-u \quad -u$

$\frac{v-u}{t} = \frac{at}{t}$

$\frac{v-u}{t} = a$

.....

(2)

(Total 4 marks)

18.

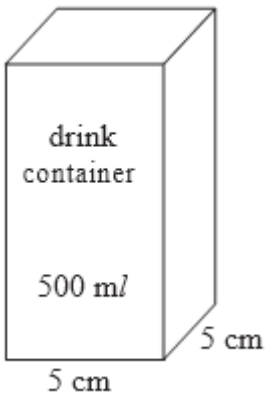

Diagram **NOT** accurately drawn

Suha Industries make drink containers.

They need to design a new container for 500 ml of drink.

The container has to be in the shape of a cuboid.
The base of the cuboid will be a square.
The square has sides of length 5 cm.

Work out the minimum height of the container.

$1l = 1000\ cm^3$

$1ml = 1\ cm^3$

$500 = 5 \times 5 \times x$

$\frac{500}{25} = \frac{25x}{25}$

$20\ cm = x$

..... cm

(Total 3 marks)

---

19. On July 1st 2004, Jack invested £2000 at 5% per annum compound interest.

Work out the value of Jack's investment on July 1st 2006

$100 + 5 = 105$

$= 1.05$

2000×1.05^2

$= £2205$

£ .....

(Total 3 marks)

20.

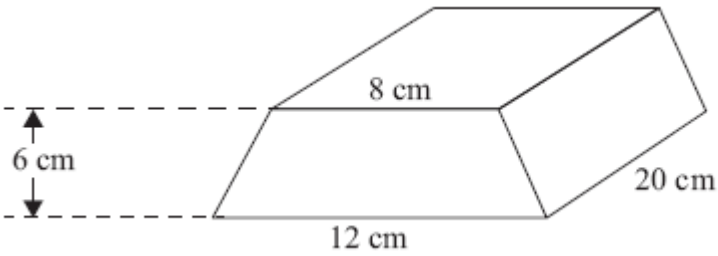

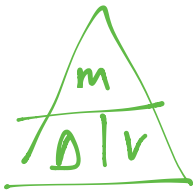

Diagram **NOT** accurately drawn

The diagram shows a solid prism made from metal.
The cross-section of the prism is a trapezium.

The parallel sides of the trapezium are 8 cm and 12 cm.
The height of the trapezium is 6 cm.
The length of the prism is 20 cm.

The density of the metal is 5 g/cm^3.

Calculate the mass of the prism.
Give your answer in kilograms.

$m = D \times V$

$V = CA \times L$

$= \frac{(8+12)}{2} 6 \times 20$

$= 1200 \text{ cm}^3$

$m = 5 \times 1200$

$= 6000 \text{ g}$

$= 6 \text{ kg}$

..... kg

(Total 5 marks)

21.

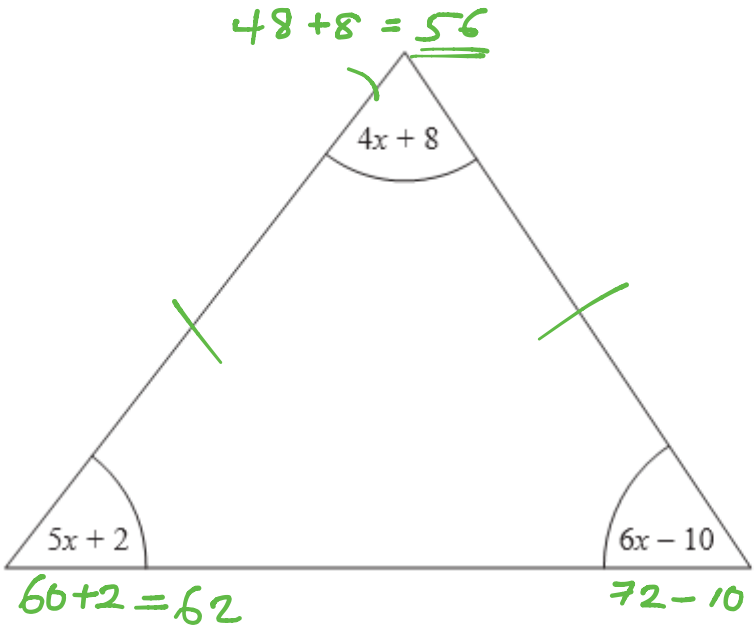

Diagram **NOT** accurately drawn

The diagram shows a triangle.

$$\begin{array}{r} 62 \\ 62 \\ 56 \\ \hline 180^\circ \end{array}$$

All the angles are measured in degrees.

Show that the triangle is isosceles.

$$5x + 2 = 6x - 10$$
$$-5x \qquad -5x$$
$$2 = x - 10$$
$$+10 \qquad +10$$
$$12 = x$$

(Total 5 marks)

TOTAL FOR PAPER IS 80 MARKS